Name: _____ Class: _____

Year 2

Remote Learning Booklet

Week 10, Term 3

Monday 13th September - Friday 17th September

Compound words

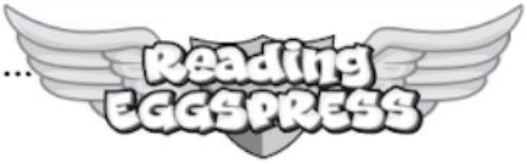

1. Copy each list word.

armpit	_____	windmill	_____	eyebrow	_____
pancake	_____	raincoat	_____	handshake	_____
freeway	_____	snowman	_____	rainfall	_____
starfish	_____	backpack	_____	leftovers	_____
shoelace	_____	grandchild	_____	teardrop	_____
anybody	_____	hairbrush	_____	strawberry	_____
uphill	_____	driveway	_____		

2. Picture words. Add the pictures to make a list word.

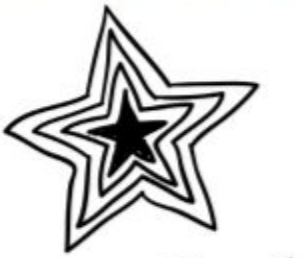
+
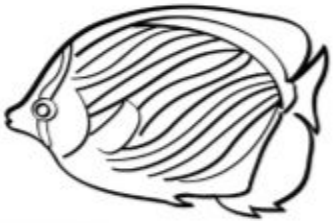
= _____

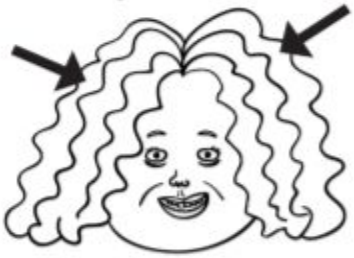
+
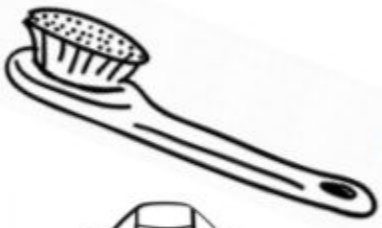
= _____

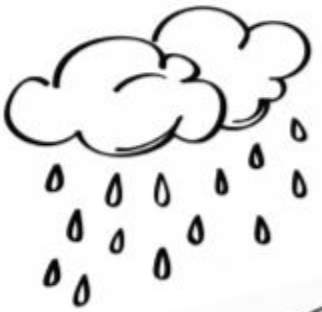
+
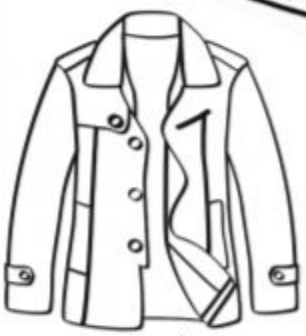
= _____

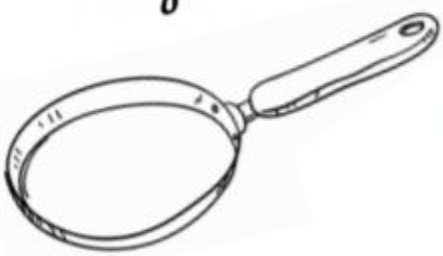
+
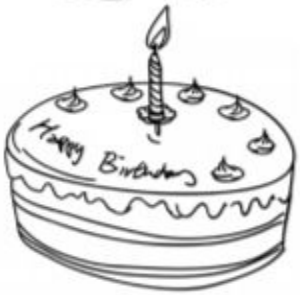

= _____

© Blake eLearning Reading Eggspress

Compound words

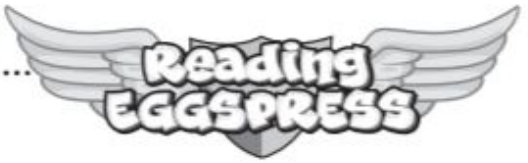

4. Underline the spelling mistakes. Write the word correctly.

Strawbery is my favourite flavour of ice-cream. _____

In winter we like to go outside and build a snoman. _____

On rainy days I pack my umbrella and raincote. _____

I packed my books and pencil case into my bakpack. _____

I couldn't find my harebrush so I had to use my comb. _____

Challenge words

5. Copy each challenge word.

outdoors	_____	background	_____
marketplace	_____	doughnut	_____
elsewhere	_____	clockwork	_____
downstairs	_____	earphone	_____
watermelon	_____	cheeseburger	_____

6. Complete the sentence with a challenge word.

When I eat _____ I always spit out the black seeds.

Dad told us to go and play _____.

We brought home a huge box of peaches from the _____.

I wanted the _____ with pink frosting and sprinkles.

I pulled my _____ out so I could hear what she was saying.

7. Word clues. Which challenge word matches?

a large round fruit with green skin _____

to run smoothly _____

an area where goods are sold _____

© Blake eLearning Reading Eggspress

Name: Date:

or

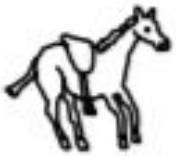

horse

cord _____	cord _____
sport _____	sport _____
score _____	score _____
story _____	story _____
afford _____	afford _____

sc_ _e

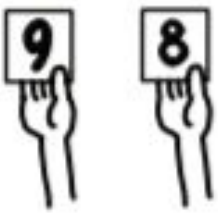

sp_ _t

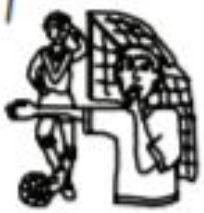

st_ _y

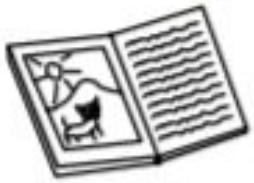

c_ _d

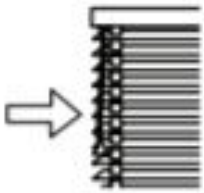

How many other words can you write that contain the sound "or"?

_____

_____

I play _____ on Saturdays.
Their team got the best _____.
I wrote a _____ about horses.
Pull the _____ to raise the blinds.
We cannot _____ a new car.

© Studyladder

Name: Date:

or

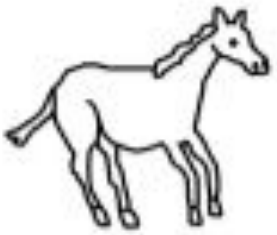

horse

fork _____	corn _____
cord _____	born _____
sort _____	horn _____
form _____	horse _____

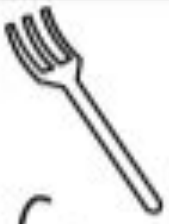

f o r k

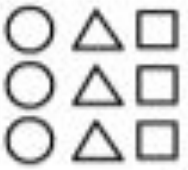

s_ _ t

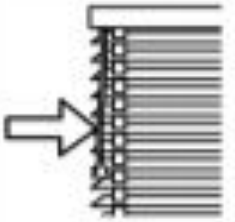

c_ _ d

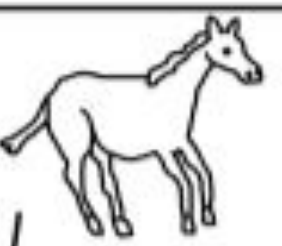

h_ _ se

b_ _ n

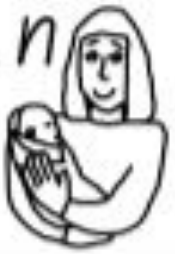

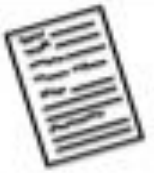

f_ _ m

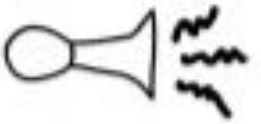

h_ _ n

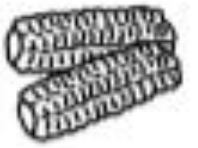

c_ _ n

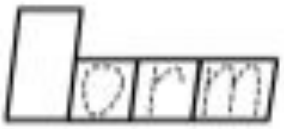

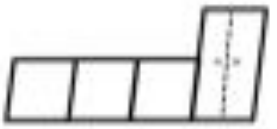

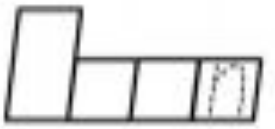

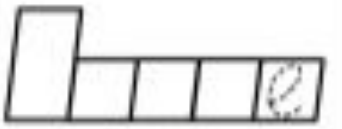

Horns can scare horses.

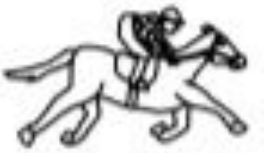

Horns _____

© www.studyladder.com.au

or

n	o	r	t	h	g	j	x	f	o	r	m
t	l	f	o	r	t	n	i	g	h	t	n
y	o	t	o	r	n	k	b	o	r	n	z
c	r	f	a	s	w	o	r	d	t	j	o
o	d	a	d	v	t	o	r	n	a	d	o
r	h	b	o	a	d	o	r	a	b	l	e
n	i	s	r	s	m	g	s	c	o	r	k
f	p	o	n	p	p	o	r	c	h	i	s
f	o	r	g	o	t	c	h	q	k	a	c
a	r	b	x	r	b	s	t	o	r	m	o
d	t	t	z	t	r	h	w	o	r	n	r
t	o	r	c	h	s	f	j	o	r	d	n

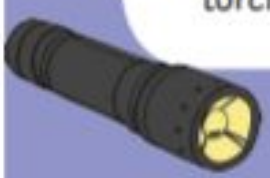

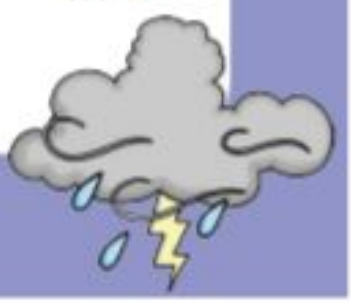

sword	cork	forgot	torn	fjord	adorn
north	storm	sport	corn	absorb	worn
fortnight	porch	form	scorn	adorable	
torch	port	tornado	lord	born	

TEST 4	NAME	DATE

Gordon the Garden Gnome

Gordon stands at the end of the path under the orange tree. His bright red cap seems to twinkle brightly under the dark green leaves.

The cap covers his head and hangs down his back like Santa's sack. The blue stripes in his jumper match his long, blue trousers, which are tucked into his shiny, black boots. He carries a spade in one hand and a little bucket of daisies in the other.

It is Gordon's face that makes him seem so special. He has fat, pink cheeks; beautiful, round, brown eyes; and a dimple in his chin. No one has heard him, but he always looks as though he is laughing.

There wouldn't be another gnome like Gordon anywhere!

Text sourced from: Targeting Text Interactively, Merryn Whitfield

Read the text and shade a bubble or write an answer to each question.

1 **Where can you find Gordon the Garden Gnome?** QUESTIONING

- ◯ next to the fence
- ◯ in the rose garden
- ◯ near the shed
- ◯ at the end of the path

2 **Gordon the Garden Gnome is a statue.** PREDICTING

◯ True ◯ False

3 **What colour is his cap?** MONITORING

4 **Is his cap long or short?** MONITORING

Achievement Standards Assessment: Comprehension Year 2 © 2013 Blake Education

5 **Which item of clothing matches his trousers?** MONITORING

_____

6 **Which two items are in his hands?** MONITORING

① _____

② _____

7 **Which words tell us about Gordon's face?** SUMMARISING

- ◯ fat, pink cheeks and round, brown eyes
- ◯ a beard and blue eyes
- ◯ freckles and big, red lips
- ◯ a long nose and green eyes

8 **Choose the word below that best tells us about Gordon.** MAKING CONNECTIONS

- ◯ nasty
- ◯ jolly
- ◯ scary
- ◯ sad

9 **Why hasn't anyone heard Gordon laughing?** QUESTIONING

- ◯ he is feeling sad
- ◯ he doesn't know how to laugh
- ◯ he is a statue and can't laugh
- ◯ he does it very softly

10 **This story tells us that it would be very likely to find another gnome like Gordon.** SUMMARISING

◯ True ◯ False

NUMBER OF CORRECT ANSWERS ___ / 10

TEST 26 NAME DATE

DRAGON FEAST

If you want to feed a dragon,
start with something hot,
spicy prawns in vindaloo,
the fiercest that you've got.
They like all kinds of fiery food,
red-hot chillies, pickled limes,
sausages in mustard, peppered crab
with toast burned fourteen times.
Follow this with deep-fried mango
in a flaming brandy sauce,
and some of the very strongest mints
to finish with, of course.

Moira Andrew

Text sourced from: Classworks Literacy, Book 2, Blake Education

Read the text and shade a bubble or write an answer to each question.

1 You need to feed a dragon food that

is _____. IDENTIFYING DETAIL

2 **What are two of the foods suggested in this poem?** IDENTIFYING DETAIL

① _____

② _____

3 **What is vindaloo?** IDENTIFYING DETAIL

- ◯ hot curry
- ◯ vegetables
- ◯ spicy rice
- ◯ casserole

Achievement Standards Assessment: Comprehension Year 2 © 2013 Blake Education

4 **The fiercest vindaloo means it is:** MAKING CONNECTIONS

- ◯ dangerous
- ◯ very spicy
- ◯ boiling hot
- ◯ angry

5 **Red-hot chillies are:** MAKING CONNECTIONS

- ◯ difficult to eat
- ◯ tasty
- ◯ sweet
- ◯ sour

6 **A lime is a type of:** MAKING CONNECTIONS

- ◯ spice
- ◯ fruit
- ◯ vegetable
- ◯ sauce

7 **Dragons like to eat very burnt toast.** IDENTIFYING DETAIL

◯ True ◯ False

8 **What is on the menu for the dragon's dessert?** IDENTIFYING DETAIL

9 **Not many children will have eaten this dessert.** PREDICTING

◯ True ◯ False

10 **What does the poem suggest the dragon should finish with?** IDENTIFYING DETAIL

NUMBER OF CORRECT ANSWERS ___ / 10

Addition and Subtraction Facts to 50

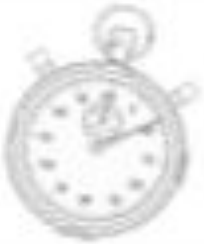

See how long it takes you to complete all of these or give yourself a set amount of time (say 5 mins) and see how many you can do.

17 + 2 =	24 - 5 =	10 + 20 =	15 + 3 =	21 - 9 =
19 - 5 =	16 - 12 =	10 + 26 =	1 + 13 =	23 - 3 =
15 - 15 =	19 - 5 =	11 + 31 =	17 + 3 =	12 + 22 =
1 + 44 =	29 - 11 =	22 + 18 =	36 - 6 =	31 - 14 =
20 + 30 =	21 + 16 =	20 + 16 =	36 - 4 =	42 - 6 =
25 - 7 =	22 + 9 =	35 - 9 =	11 + 31 =	32 + 16 =
32 - 12 =	36 + 11 =	38 - 2 =	33 + 1 =	37 - 5 =
40 - 5 =	28 + 9 =	1 + 49 =	35 + 8 =	23 - 15 =
34 - 11 =	17 + 19 =	30 - 19 =	38 + 4 =	32 - 16 =
42 - 7 =	44 + 5 =	48 - 9 =	50 - 0 =	3 + 38 =

Patterns and rules – recording patterns in tables

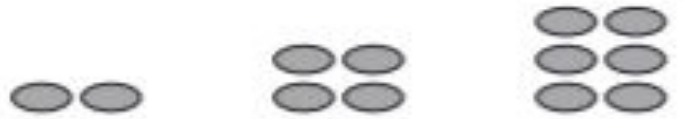

We can record patterns by drawing them. Look at this growing pattern.

Stage 1 **Stage 2** **Stage 3**

We can also record the same patterns in a table.

Stage	1	2	3
Number of	2	4	6

1 Record each growing pattern in its table.

a

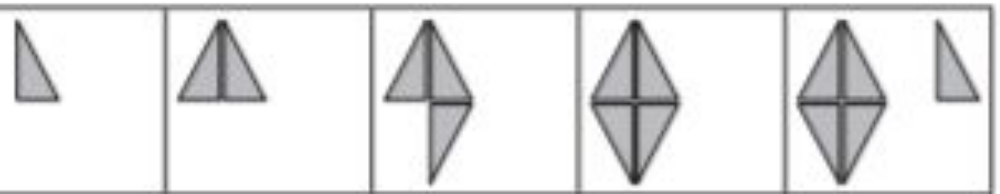

Stage	**1**	**2**	**3**	**4**	**5**
Number of					

b

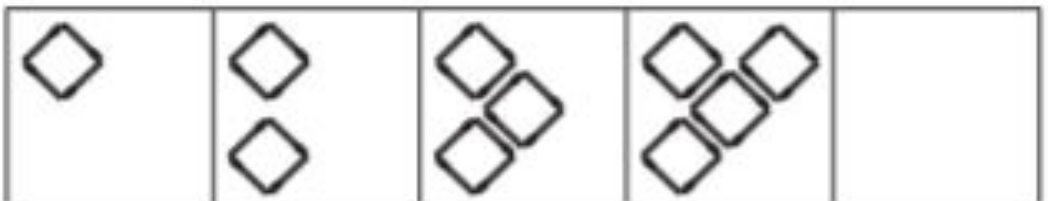

Stage	1	2	3	4	5
Number of	4				

c Can you work out how many matchsticks would be in stage 5? Add it to the table and tell someone how you did it.

Copyright © 3P Learning

Name _____ Date _____

Number Patterns (B)

1.

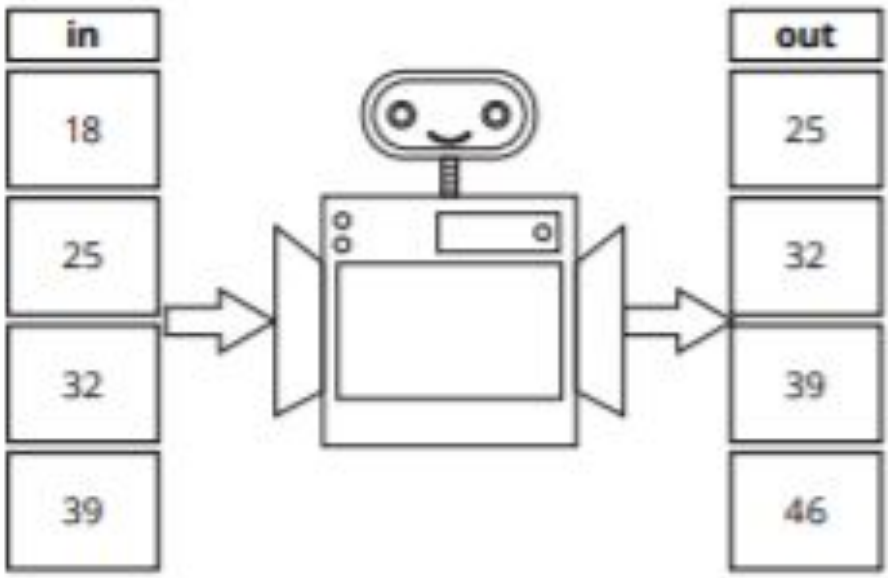

Can you work out what the robot is doing in his tummy to change the numbers that go inside? Write the rule on his tummy.

2. Work out the pattern, and then fill in the missing numbers in these number patterns.

a)	3	5				13			19	
b)	5	10			25	30			45	
c)	100		80			50	40			10
d)	6			15	18			27		33

teachstarter

3D space – faces, edges and corners

Edges are formed when 2 **faces** meet.
Corners are formed when 2 or more edges meet.

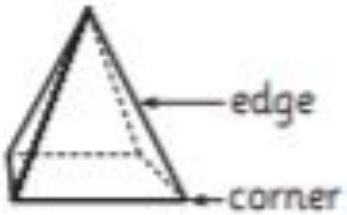

This square pyramid has 5 **faces**.
It has 8 **edges** and 5 **corners**.

You will need: a partner classroom objects

What to do:

Your task is to investigate the faces, edges and corners of some common classroom or household objects. Record the number of each to finish the fact files.

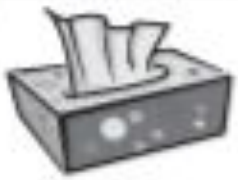

faces
edges
corners

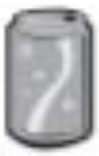

faces
edges
corners

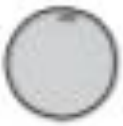

face
edges
corners

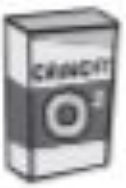

faces
edges
corners

What to do next:

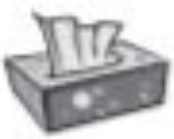

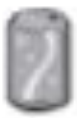

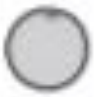

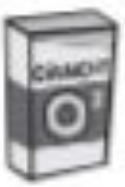

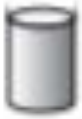

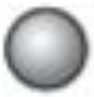

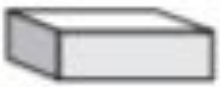

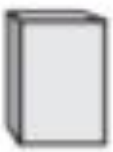

Draw lines to join the objects with their matching solids below.

Copyright © 3P Learning

Name: _____ Date: _____

2D Shapes and 3D Objects

1.

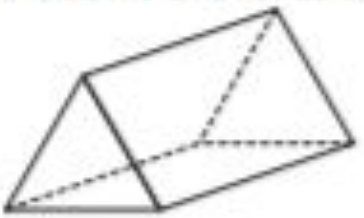

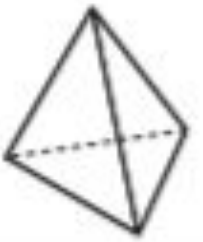

Write the name and features of these 3D objects.

Name:

faces	corners	edges

Name:

faces	corners	edges

2.

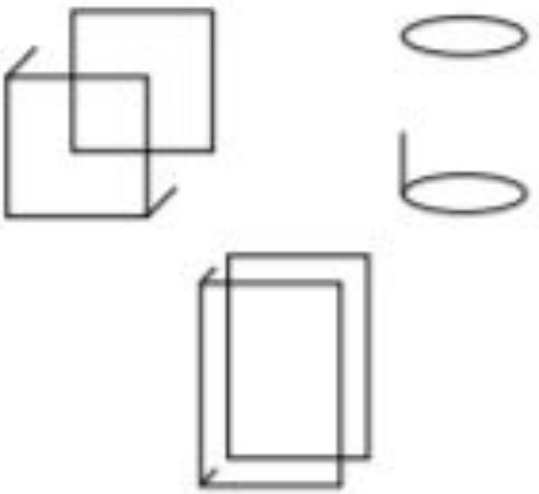

Add lines to complete the 3D objects in the box below. Then draw any 2D shapes that could be linked to the 3D objects in the second box.

3. Add labels by writing the names of the 3D objects and 2D shapes.
4. Next to each object, write the number of corners.
5. List materials that you could use to make a model of a 3D object.

_____

_____

teachstarter

Mindfulness Challenge Cards

Squeeze all of your muscles. Firstly, can you relax your hands, then shoulders, neck, tummy, legs, feet and lastly, toes?

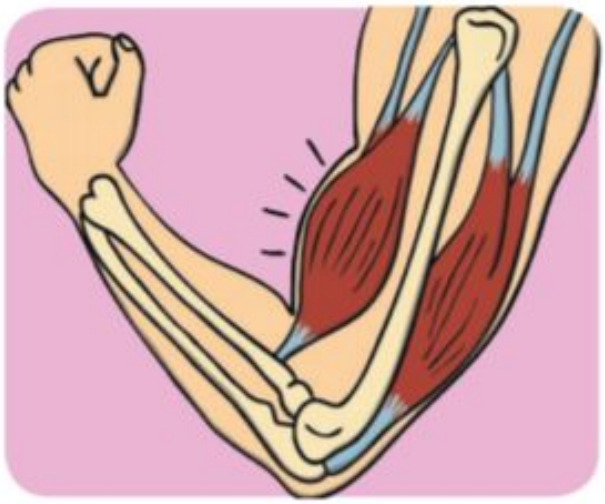

twinkl.com

Mindfulness Challenge Cards

Lie down with a teddy on your tummy. Breathe in and out. How does teddy move?

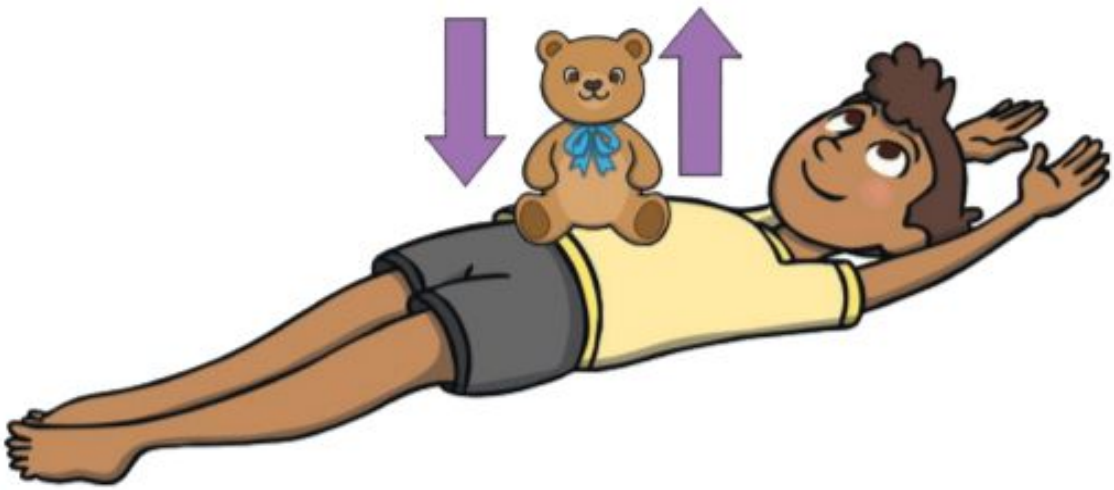

twinkl.com

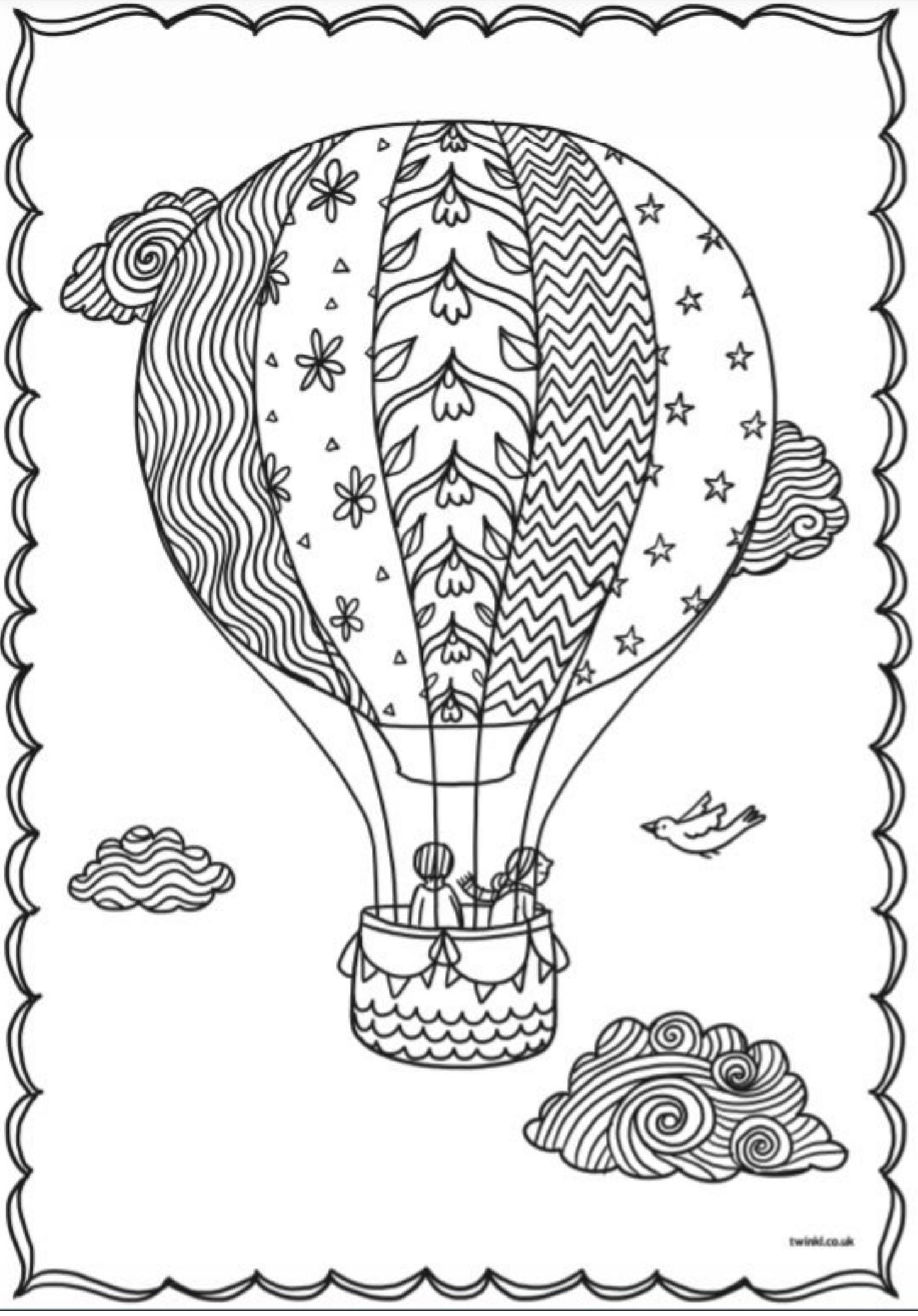
twinkl.co.uk